FUN WITH π

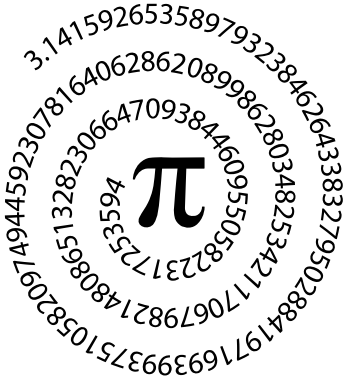

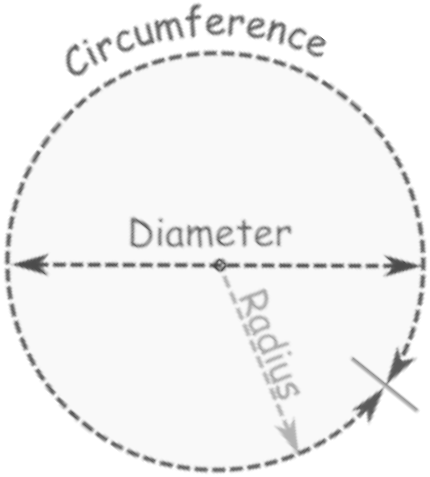

$C = d\pi$

$C = 2r\pi$

$\pi = C/d$

$\pi = 3.14$

C= Circumference
d = diameter
r = radius
π= pi

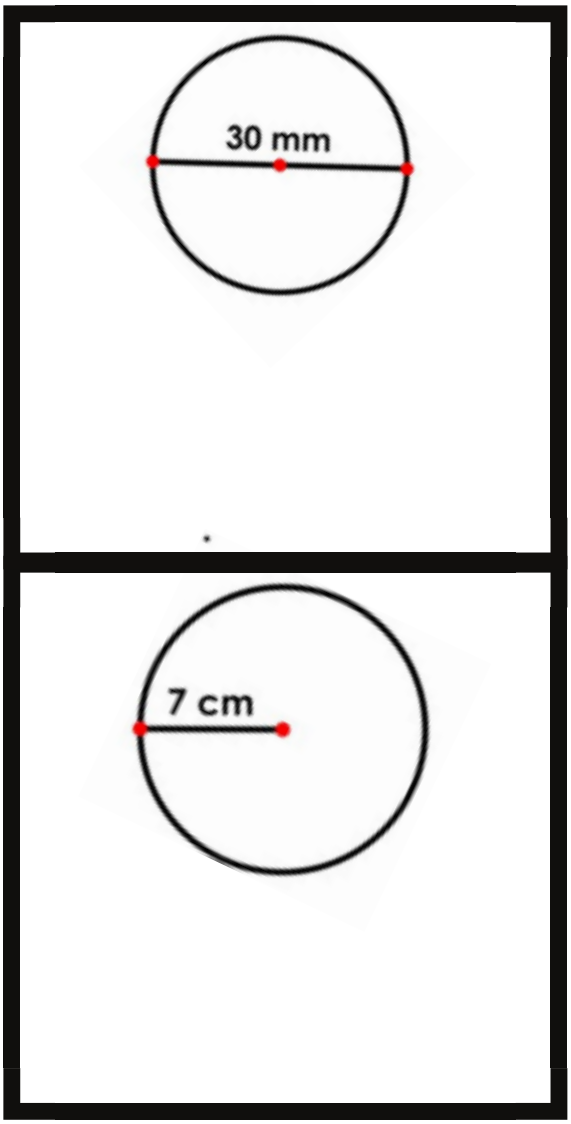

Determine the circumference based on pi and the graphics.

Color the Pi symbol:

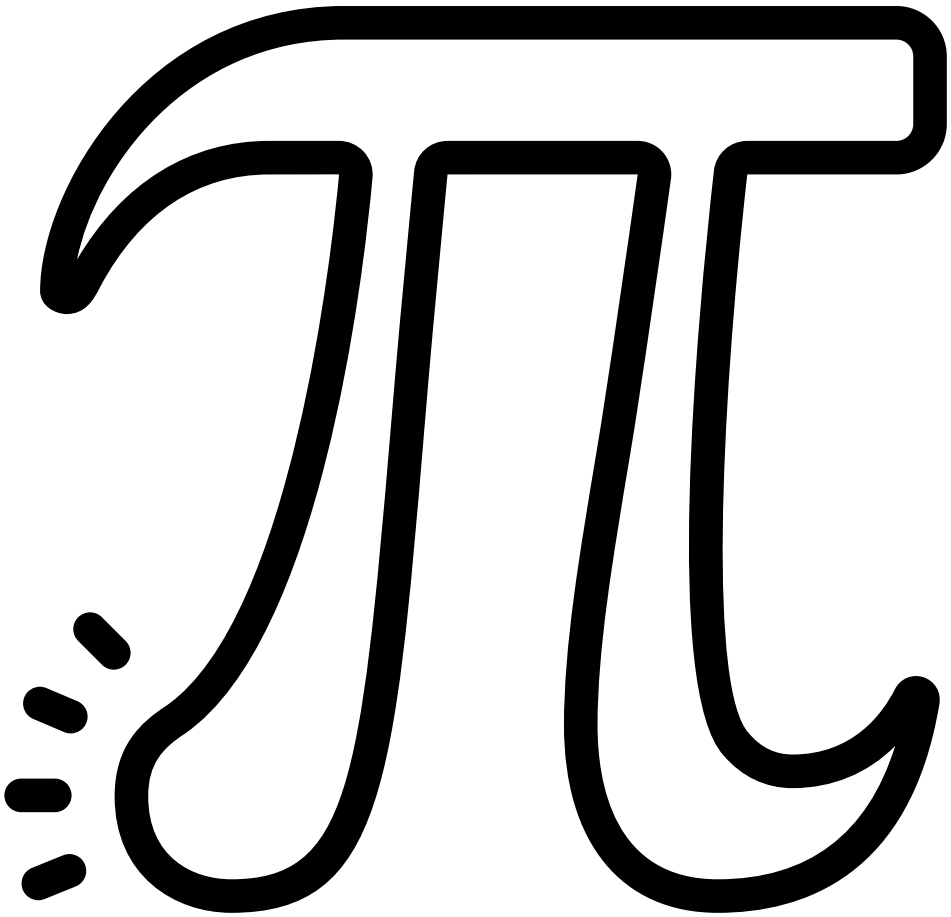